Fractions 3

Séance 39

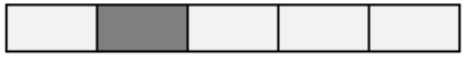

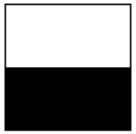

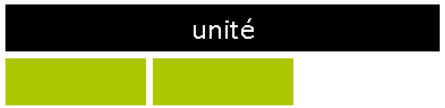

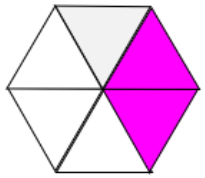

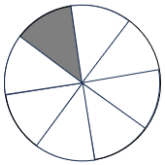

→ **Relie** chaque représentation à sa fraction.

$\frac{2}{6}$

$\frac{1}{5}$

$\frac{1}{2}$

$\frac{1}{8}$

$\frac{2}{3}$

Fractions 3

Séance 39

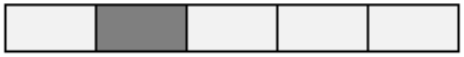

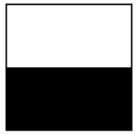

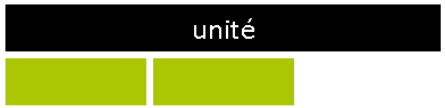

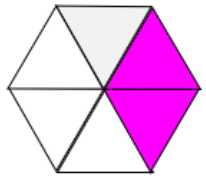

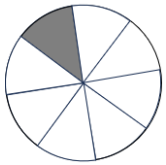

→ **Relie** chaque représentation à sa fraction.

$\frac{2}{6}$

$\frac{1}{5}$

$\frac{1}{2}$

$\frac{1}{8}$

$\frac{2}{3}$

MHM CE1